SOUTH LAKES WILD ANIMAL PARK

Mathematics Resource Pack

WRITTEN BY LEADING MATHEMATICS TEACHERS IN CUMBRIA:

- *John Pearson - Abbotsmead Junior School*
- *Caroline Vernon - South Walney School*
- *Jackie Rushton - St James School, Barrow*
- *Amanda Holliday - Numeracy Consultant*

SUPPORTED BY:

- *Education Business Partnership, Kendal*
- *Cumbria Local Education Authority*
- *South Lakes Wild Animal Park, Dalton*

The National Numeracy *Strategy in* Cumbria

MATHS YEAR 2000

COUNTY COUNCIL

Wildlife Information - Rhino Sheet
RECEPTION

1. How many do you see when you walk around? Use tally's to record.

	Tally	Total
Webbed feet		
2 feet		
4 feet		

2.

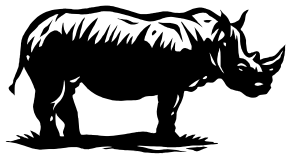

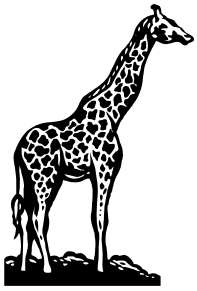

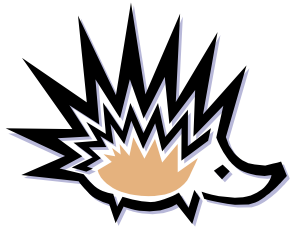

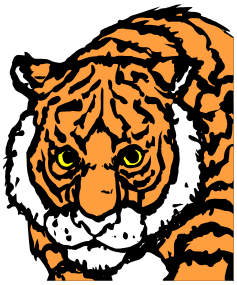

How many of each of these animals do you see?

3.

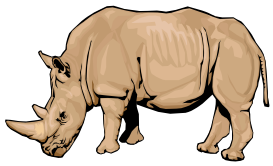

Rhino

Can you match the animal with the size?

Meerkat

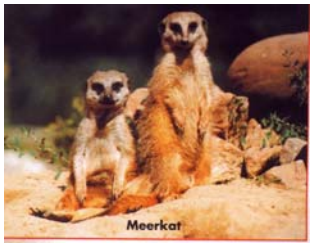

Red Panda

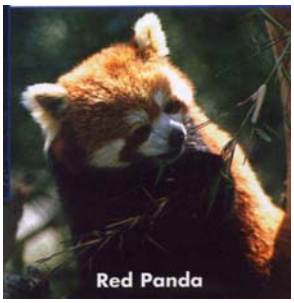

TALL

Geoffroys Cat

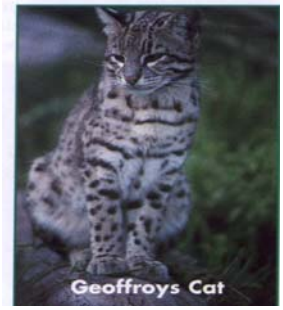

Tortoise

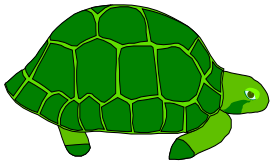

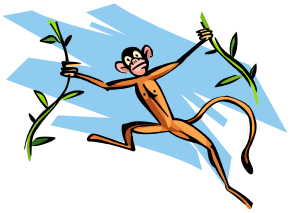

HEAVY

Gibbon

LIGHT

Tiger

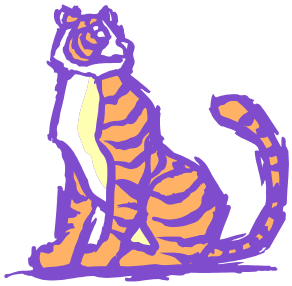

Tapir

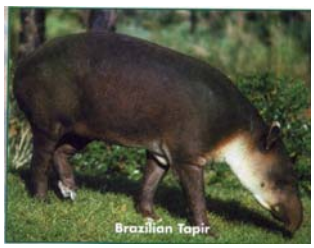

Giraffe

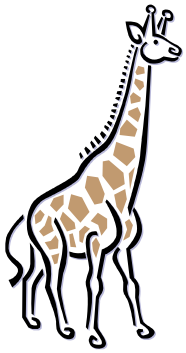

4. Look at the signs when you walk about.

What shapes do you see?

Draw each of the different shapes.

5.

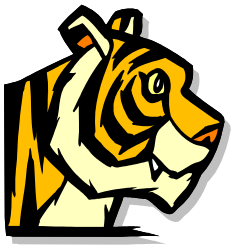

When do they feed the tigers?

Morning or afternoon?

_____

6.

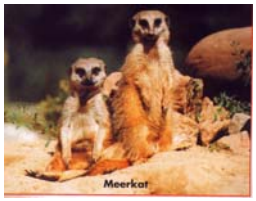

Find the meerkats pen

How many steps is the long wall?

How many steps is the short wall?

Write your answers on this plan.

7. Look at the tiger's face.

Draw it.

If you draw a line down the middle of the face. What do you see? Look at the patterns.

8. Draw :

1 tiger

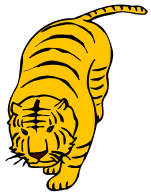

2 rhinos

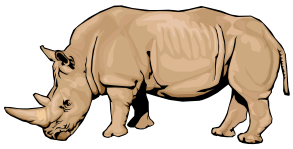

3 giraffes

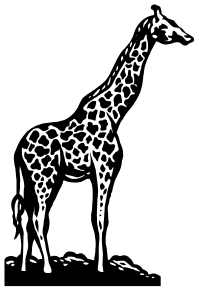

4 monkeys

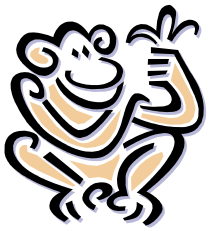

5 kangaroos

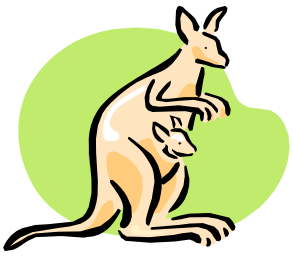

6 ducks

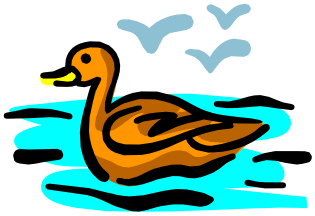

7 tortoises

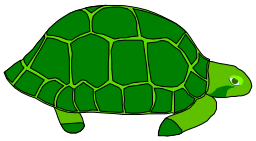